ASSIGNMENT #18: Parallel Lines Cut by Transversal

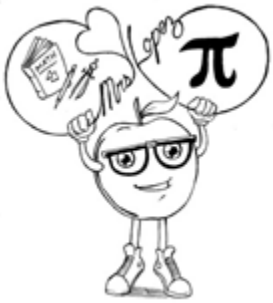

Name: _____ Period: _____ Date: _____

Identify if the angles are Linear Pairs, Vertical, Corresponding, Alternate Interior, Alternate Exterior, or Consecutive Interior. Create the appropriate equation.

Score: /10

1)

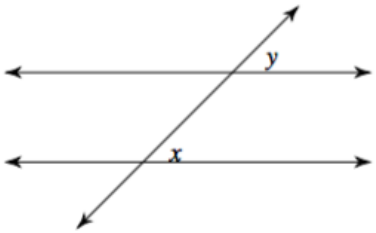

2)

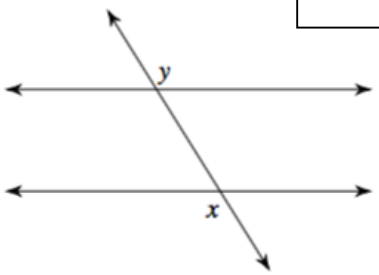

3)

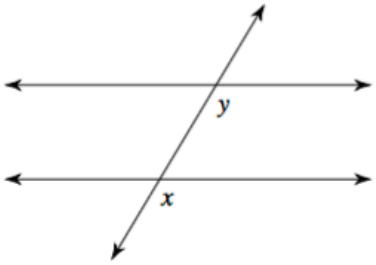

4)

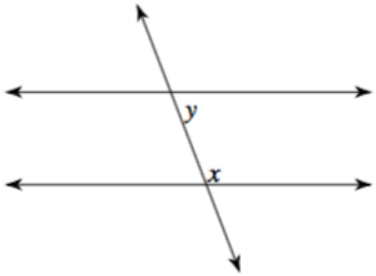

5)

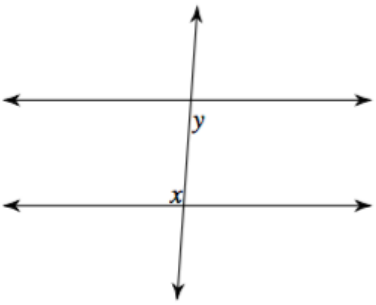

6)

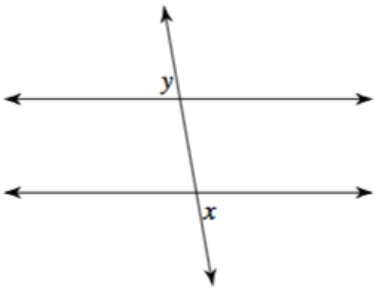

Solve for x.

7)

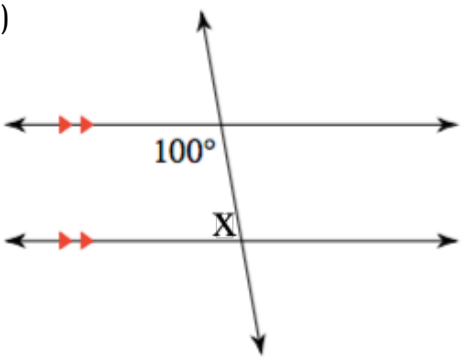

8)

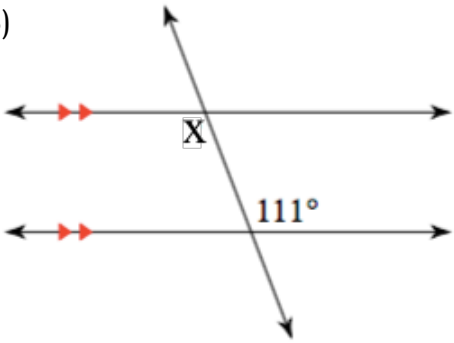